# Properties of Shape

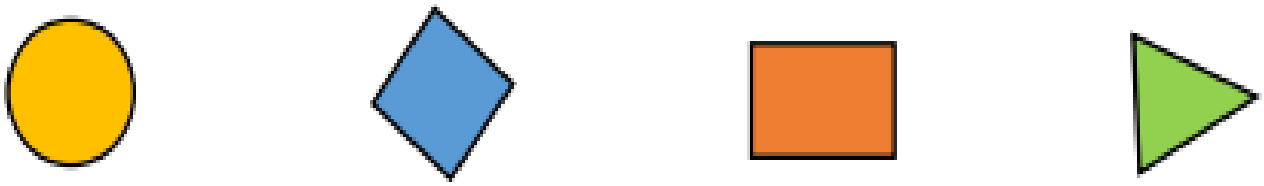

Match the names of the shapes to the pictures.

Square Triangle Rectangle Circle

What is the difference between a 2-D and 3-D shapes?

_____

_____

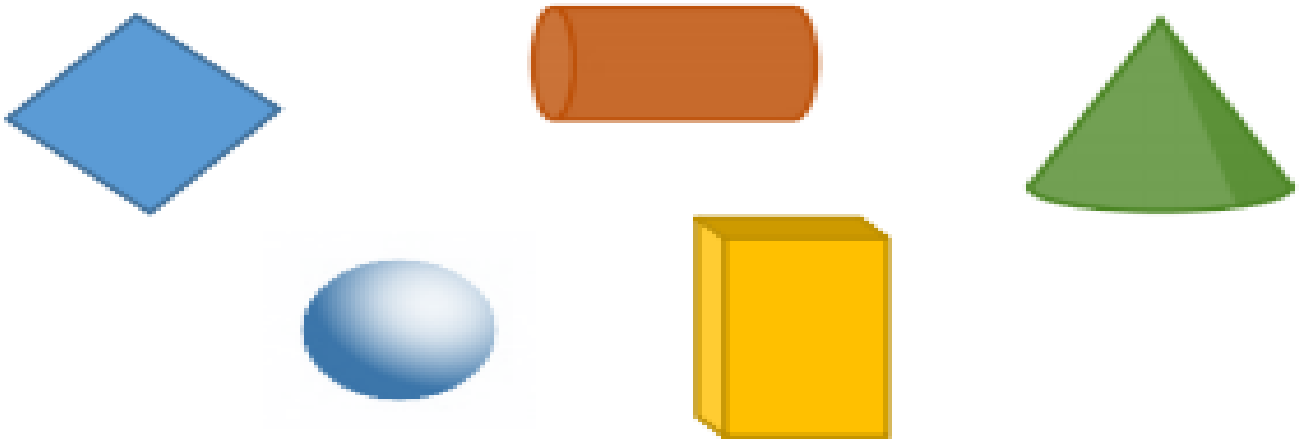

Which shape is the odd one out?
Explain why.

## Match the shapes to the number of sides.

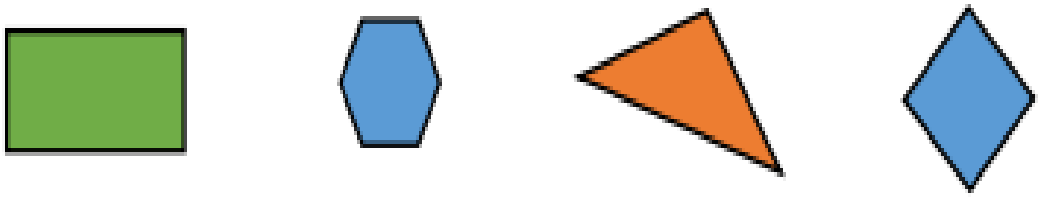

Six Four Three

## Colour the four-sided shapes.

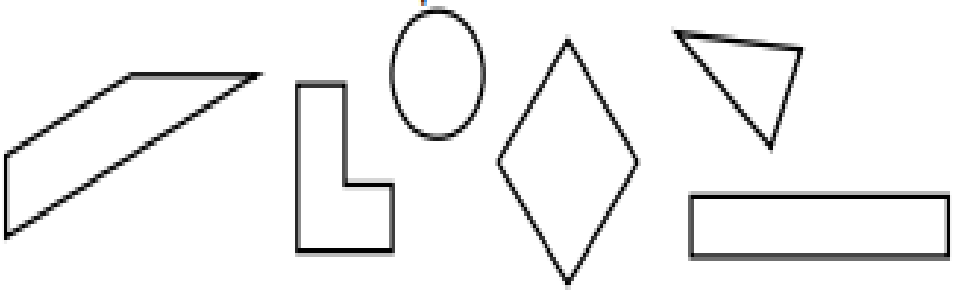

## Complete the table.

| Name | Shape | Number of sides |
|---|---|---|
| Pentagon | 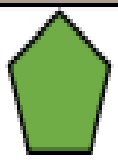 | |
| Rectangle | 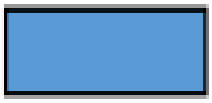 | |
| Square | 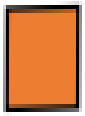 | |
| Triangle | 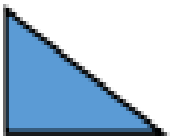 | |
| Hexagon | 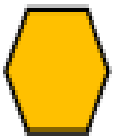 | |